Name _____

Lesson 7 Reteach

Subtract to Take Apart 10

1

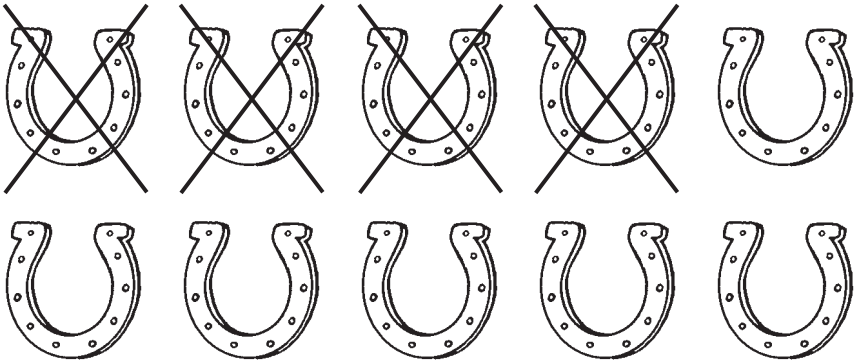

10 ◯ 4 ◯ 6

2

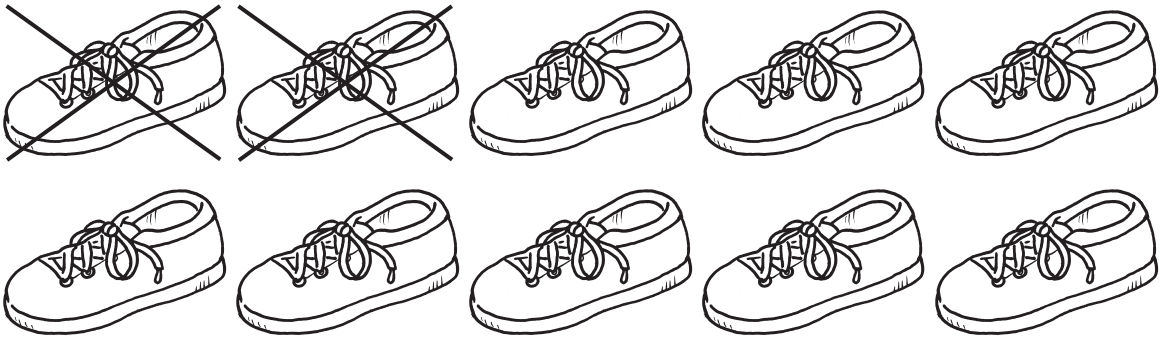

10 ◯ 2 ◯ 8

1 2 Write a number sentence to show how many are left.

Copyright © The McGraw-Hill Companies, Inc. Permission is granted to reproduce for classroom use.