My Homework

Lesson 6

Problem Solving: Write a Number Sentence

How many are left?

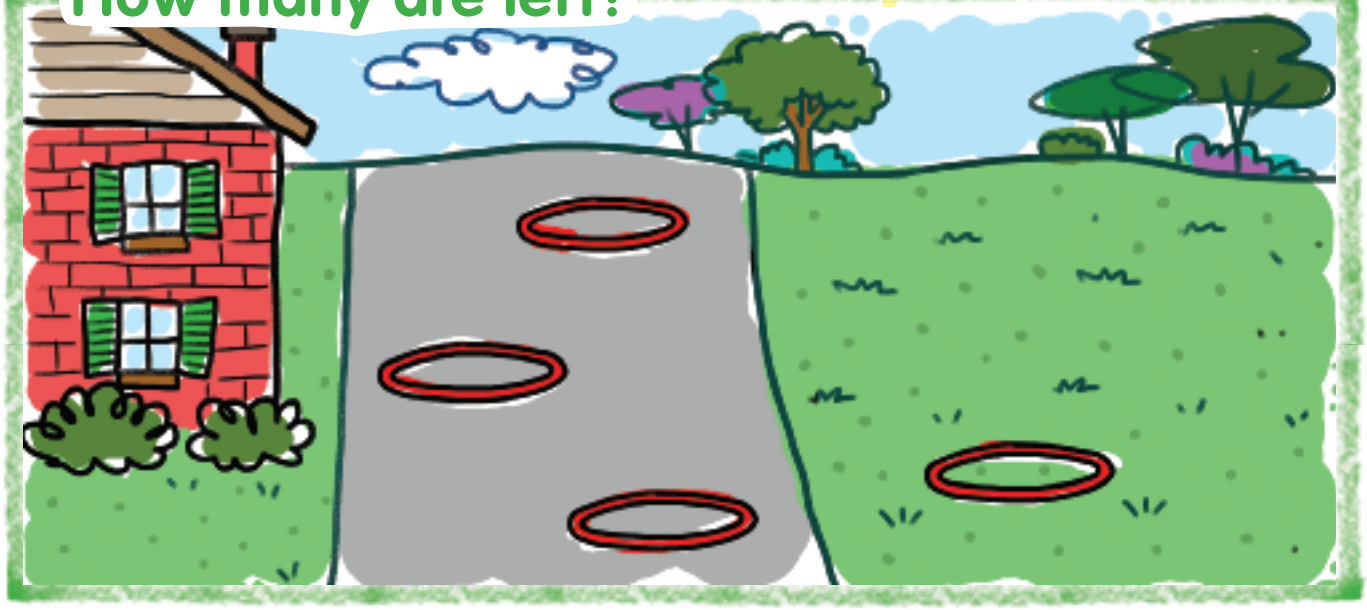

Write a Number Sentence

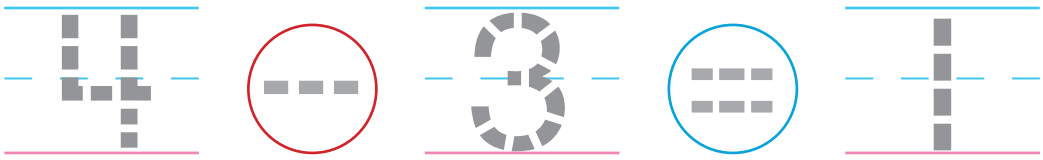

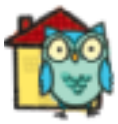

Directions: Use pennies to model the subtraction story. There are four hula hoops. Three hula hoops are being used. Trace the number sentence to show how many hula hoops are left on the ground.

Copyright © The McGraw-Hill Companies, Inc.

How many are left?

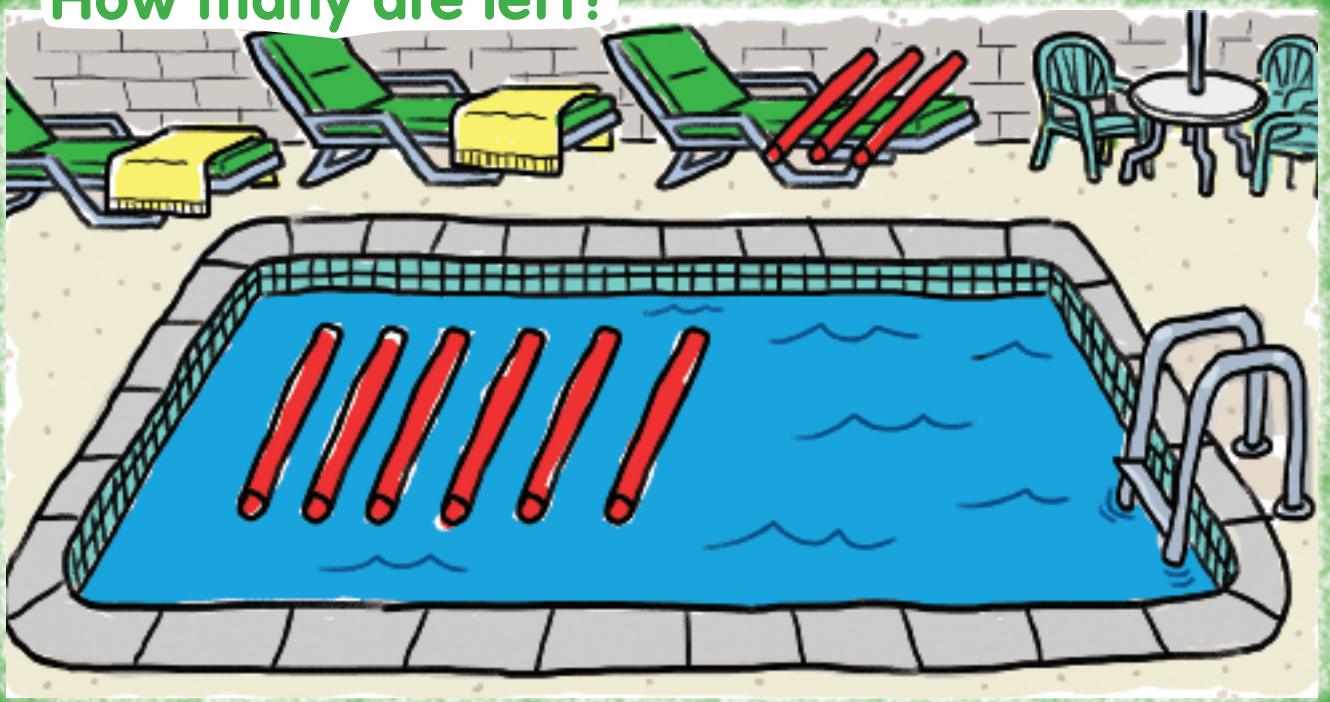

Write a Number Sentence

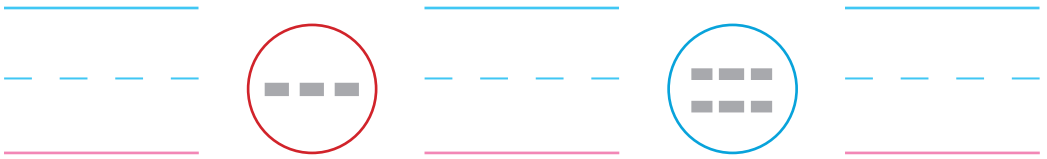

Directions: Use pennies to model the subtraction story. There are nine pool noodles. Six of them are being used. Write a number sentence to show how many are left.

Math at Home Take advantage of problem-solving opportunities during daily routines such as riding in the car, bedtime, doing laundry, putting away groceries, and so on.

Copyright © The McGraw-Hill Companies, Inc.