Name .....

My Homework

Lesson 3
Use the – Symbol

Homework Helper

eHelp Need help? connectED.mcgraw-hill.com

1

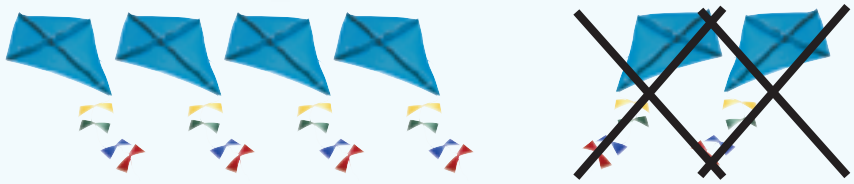

6 – 2 is 4.

2

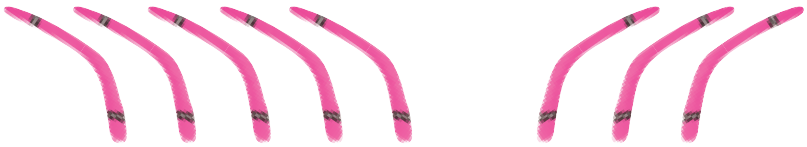

___ – ___ is ___.

3

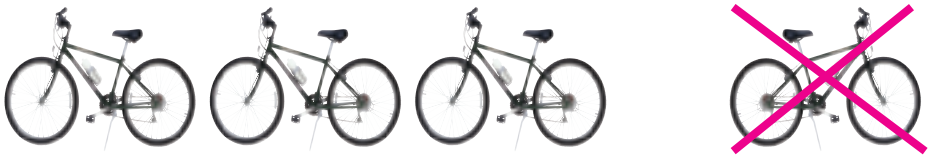

___ – ___ is ___.

Directions: 1–3. Count and write the number of objects. Trace the minus sign. Draw an X on the objects that are going away. Write the number that tells how many are going away. Write the number that tells how many are left.

Copyright © The McGraw-Hill Companies, Inc. (t) C Squared Studios/Getty Images; (c) Mark Steinmetz/The McGraw-Hill Companies, Inc.;(b) C Squared Studios/Getty Images

4

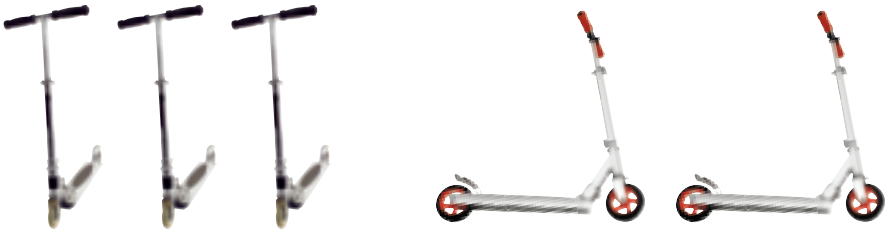

_____ – _____ _____ is _____.

5

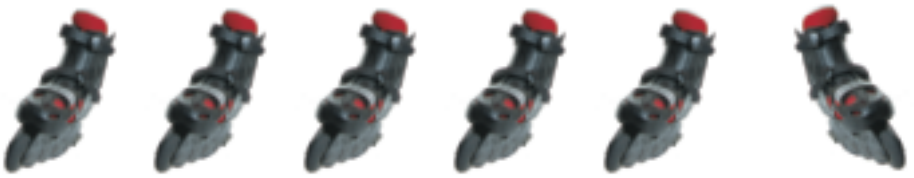

_____ – _____ _____ is _____.

Vocabulary Check

Vocab

6

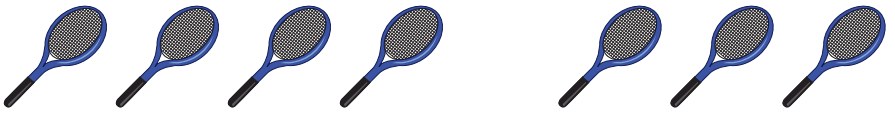

minus sign (–)

7 – 3 is _____.

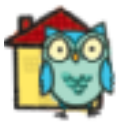

Directions: 4–5. Count and write the number of objects. Trace the minus sign. Draw an X on the objects that are going away. Write the number that tell how many are going away. Write the number that tells how many are left. **6.** There are seven tennis rackets. Three are being used. Draw an X on each racket that is being used. Trace the minus sign. Tell how many are left. Write the number.

Math at Home Draw 9 squares on paper. Have your child put an X on 6 squares. Have your child write the number that tells how many are left.

Copyright © The McGraw-Hill Companies, Inc. (tl) Stockdisc/Getty Images; (tr) Digital Vision/Getty Images; (b) RubberBall Productions